BHAKT ENGLISH MEDIUM SCHOOL

K.G. section 2020-21

Jr. KG. Practice Worksheet 2 Subject:-Maths

Q 1 Write the following numbers.

1	2	3	4	5

6	7	8	9	10

Q 2

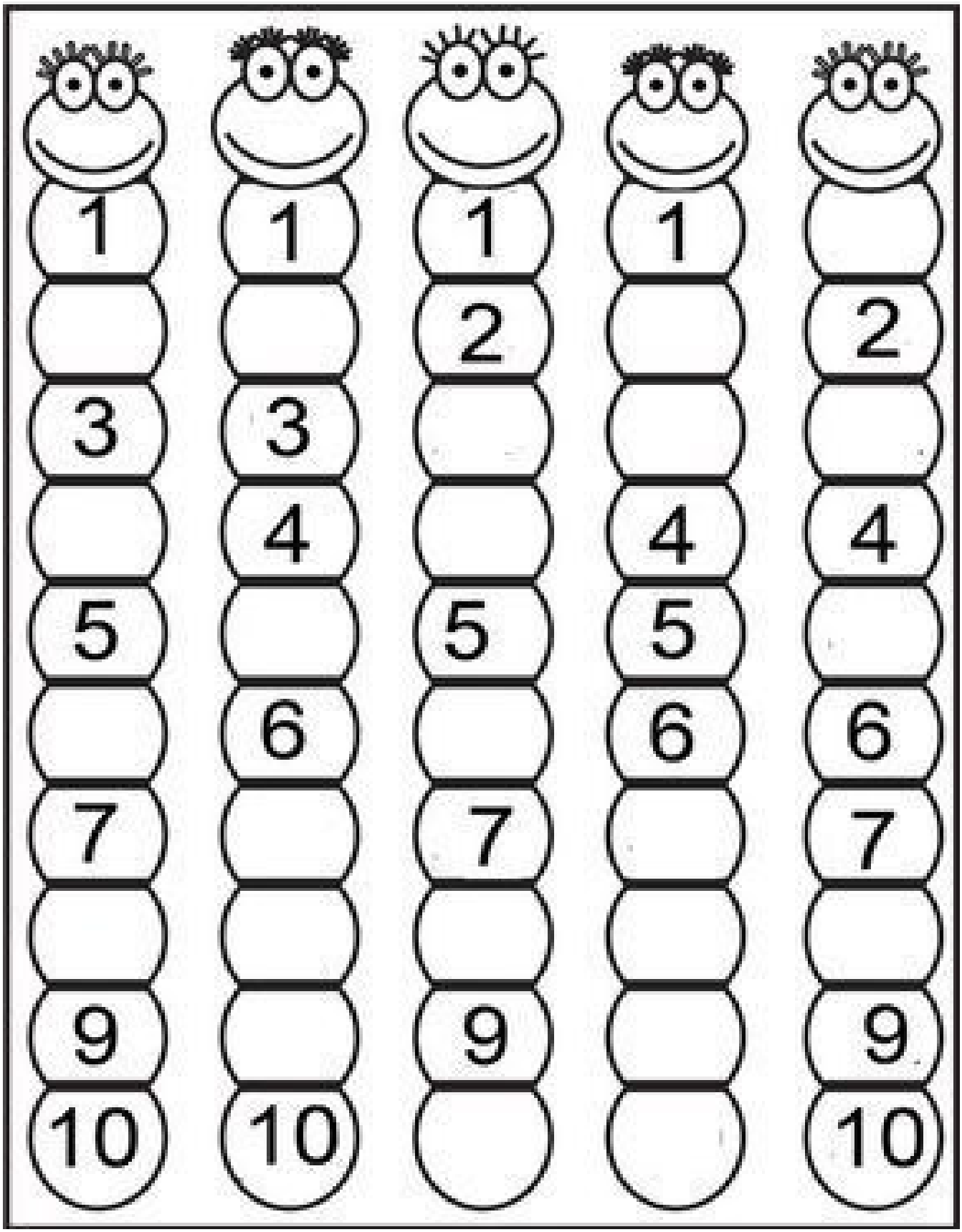

Write the missing numbers.

Q 3

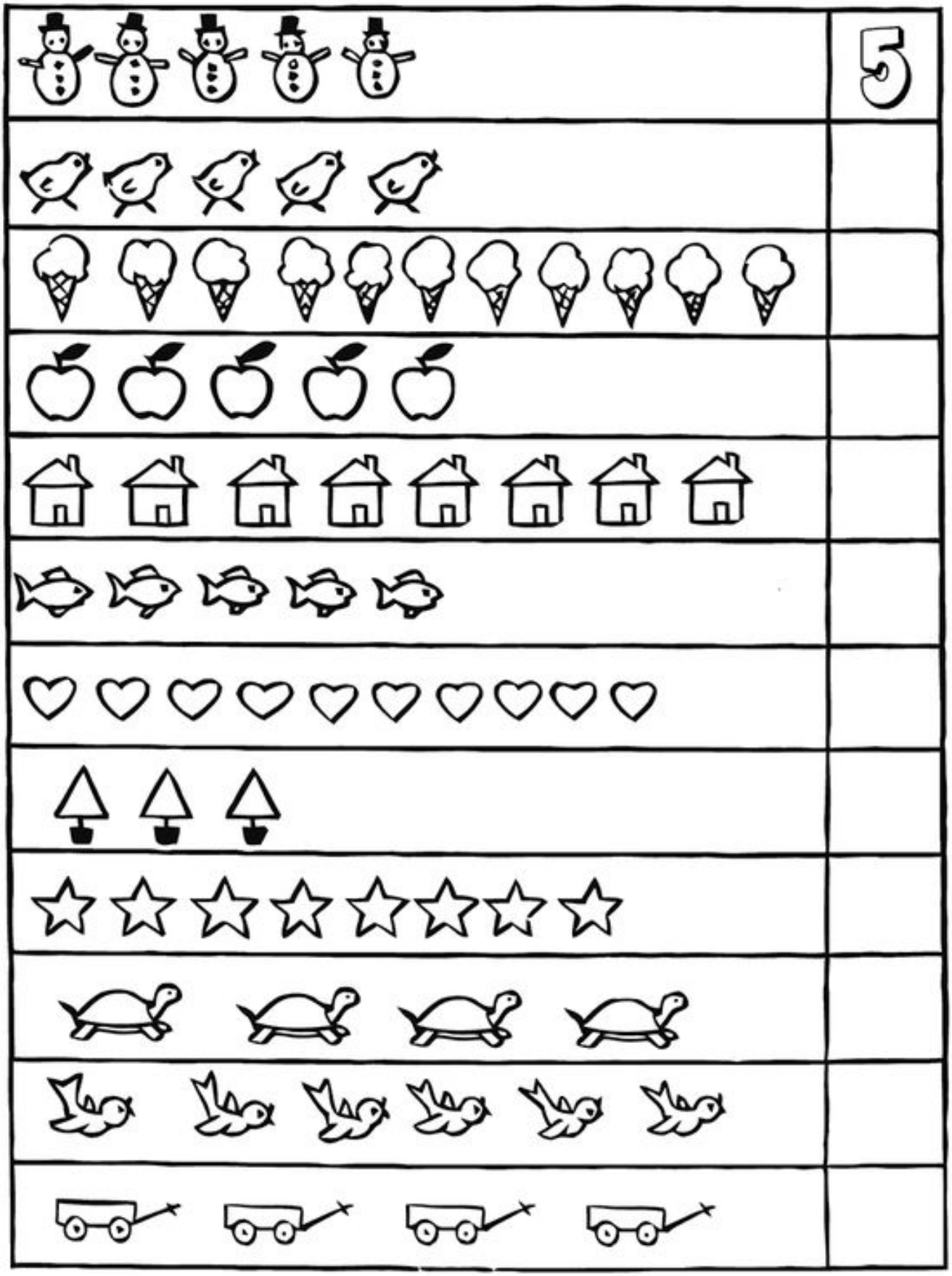

Count and write the number.

Q 4

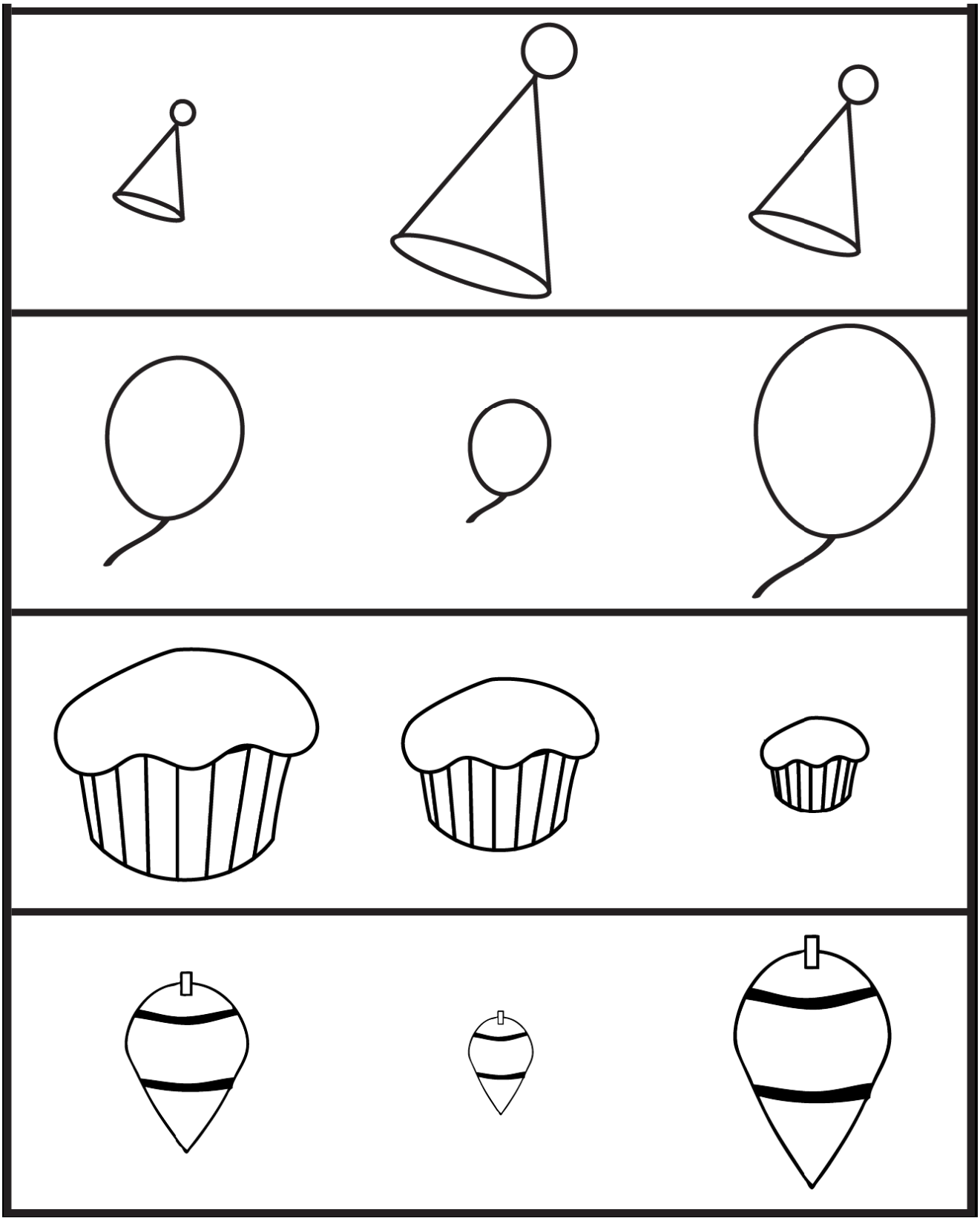

Circle the biggest object.

Q 5

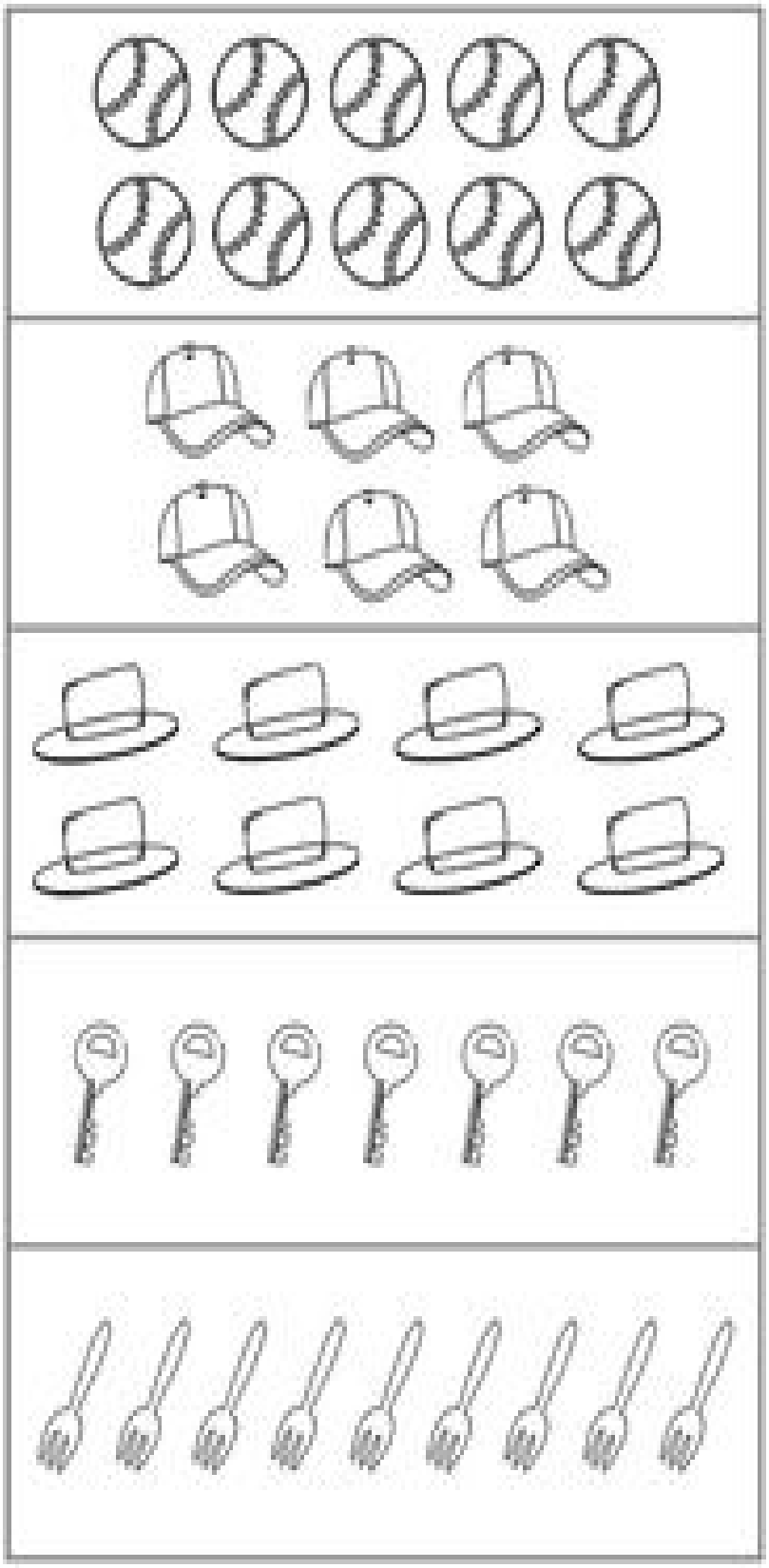

Count and match with the correct number.

9

7

8

10

6

Q6

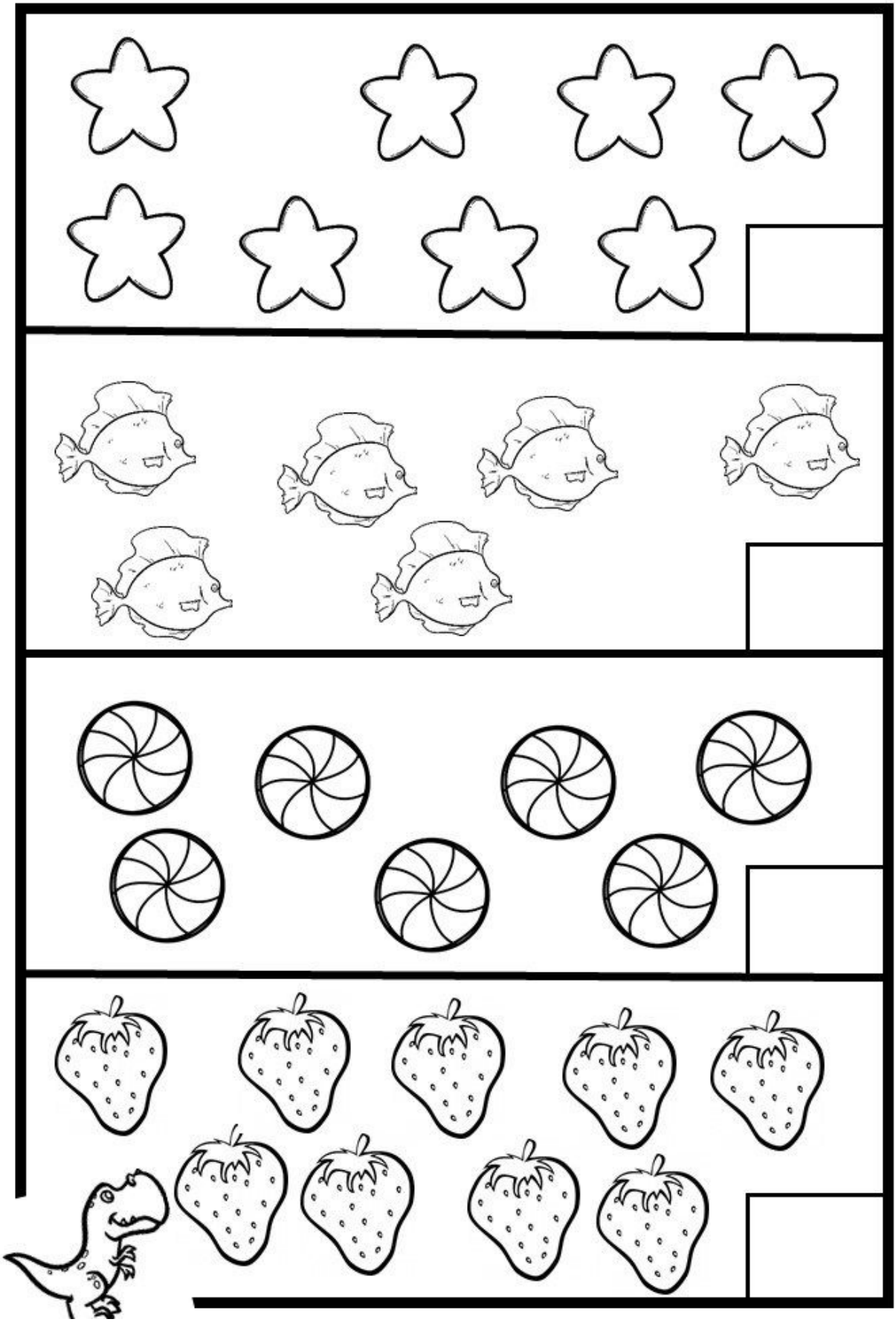

Count and write the correct number.